Descreve o mais pormenorizadamente possível as seguintes imagens

1

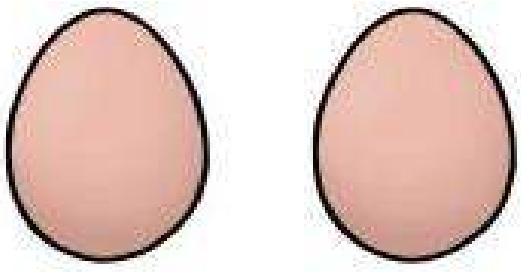

2

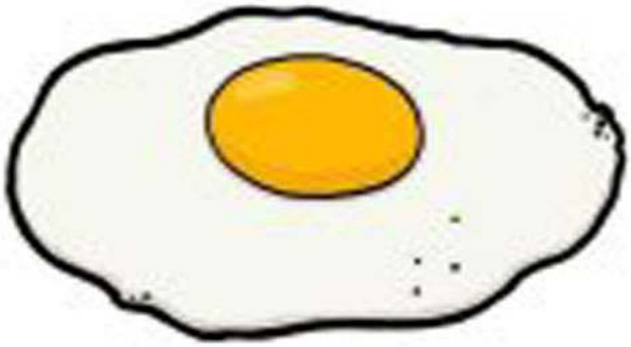

3

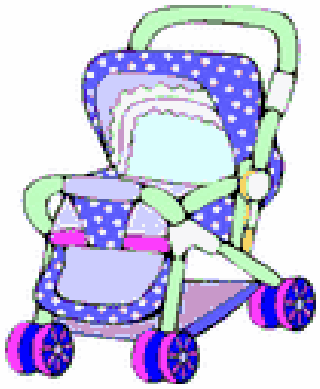

4

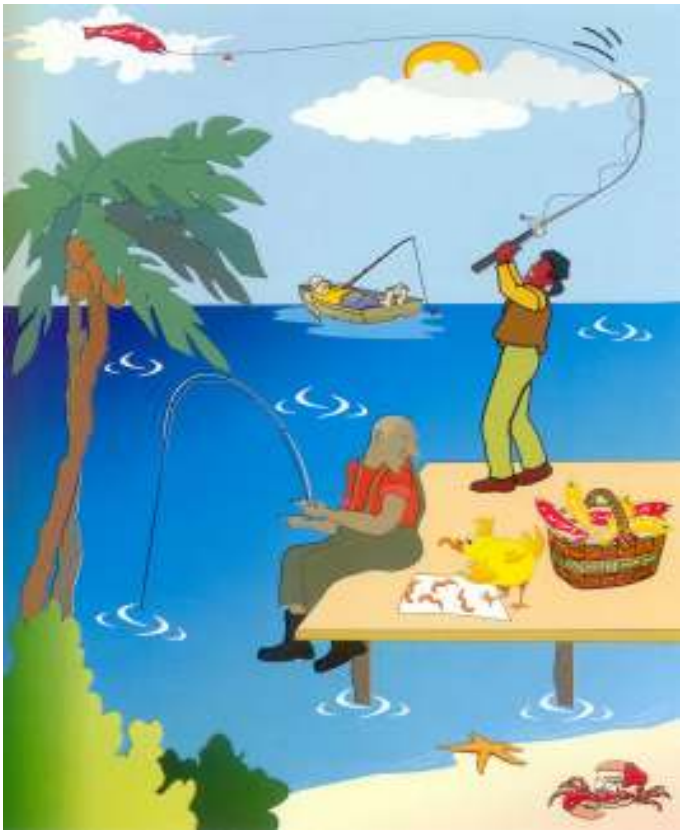

5

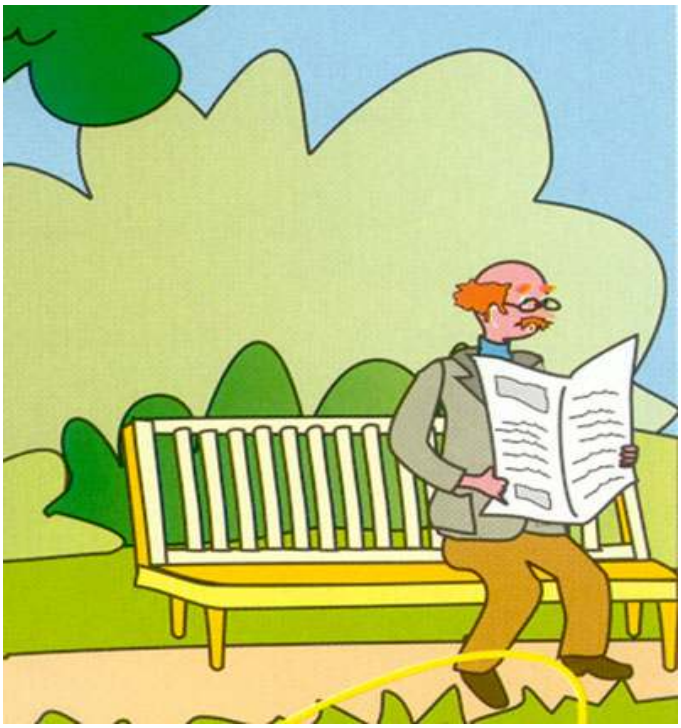

6

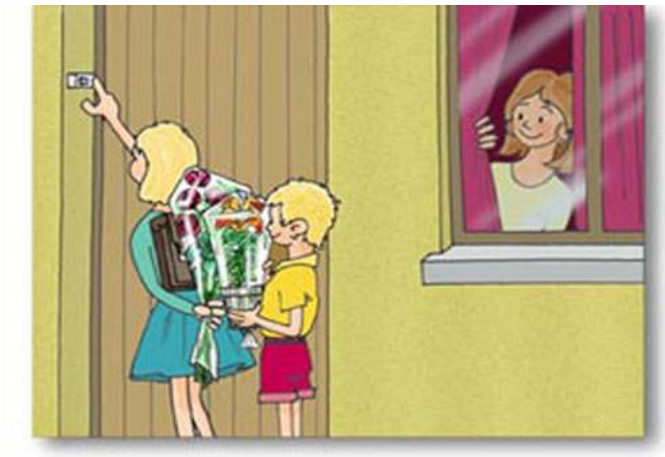

7

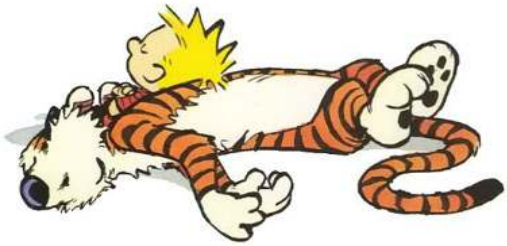

8

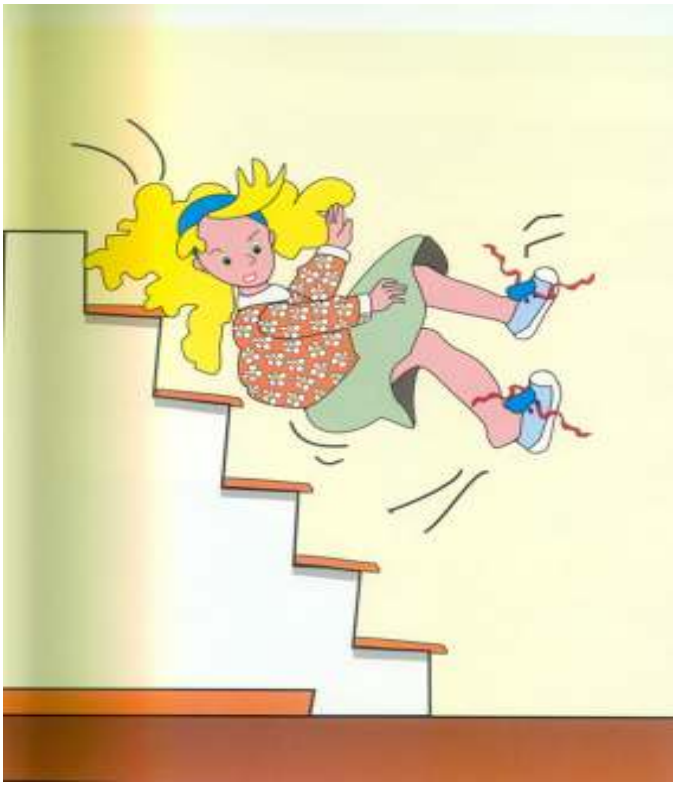